PROVERTO
Educational Publishers • Opvoedkundige Uitgewers

2021

Guiding the leaders of tomorrow

www.proverto.co.za

ECONOMICS

GRADE 10

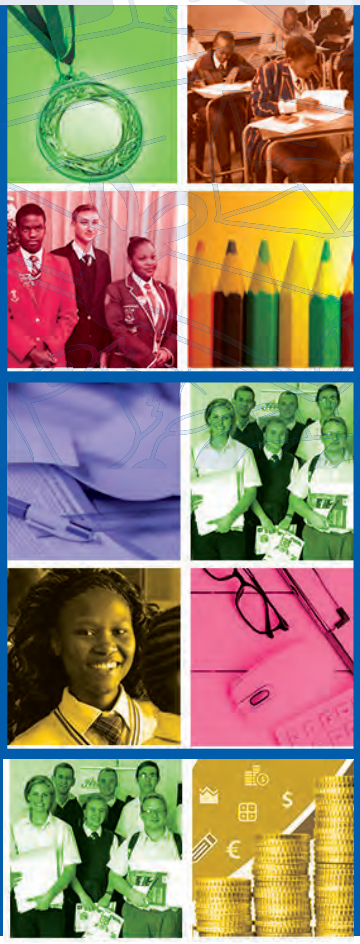

HIGH SCHOOL OLYMPIAD

PREPARATION STUDY GUIDE

ROUND 1 & 2

2020 PAST PAPERS and Memorandums

100 % CAPS Curriculum Assessment Policy Statements

Advertisers and Sponsors

BCC BOSTON City Campus Education. For Life.

DUT DURBAN UNIVERSITY OF TECHNOLOGY INYUVESI YASETHEKWINI YEZOBUCHWEPHESHE

NELSON MANDELA UNIVERSITY

higher education & training Department: Higher Education and Training REPUBLIC OF SOUTH AFRICA

Tshwane South TVET College "achieve the future"

UNIVERSITY OF JOHANNESBURG

Follow us on Facebook for the latest Olympiad updates www.facebook.com/Proverto

WE PROMISE YOU A WORLD-CLASS* EDUCATION

- Postgraduate
- Degrees
- Diplomas
- Higher Certificates
- Occupational Courses
- Short Learning Programmes

boston.co.za

APPLY NOW

BCC
BOSTON
City Campus
Education. For Life.

Serious about Education.
Serious about You.

*Accredited by the British Accreditation Council.

*Accreditation Council for Business Schools & Programs, United States of America.†

PAYMENT PLANS. TEXTBOOKS INCLUDED. | National Call Centre 0861 BOSTON | 46 Support Centres Nationwide

Boston City Campus (Pty) Ltd Reg. No.1996/013220/07 is registered with the Department of Higher Education and Training as a private higher education institution under the Higher Education Act, 1997 (Act No.101 of 1997). Registration Certificate No. 2003/HE07/002.

†Candidate for Accreditation of specific programs.

PROVERTO
Educational Publishers • Opvoedkundige Uitgewers

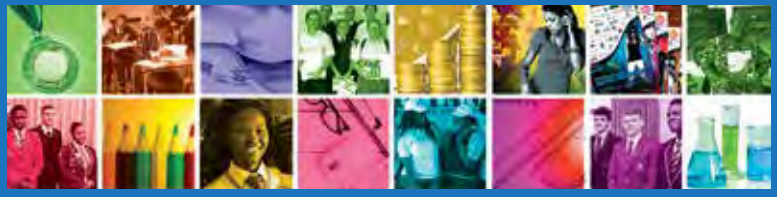

www.proverto.co.za

NATIONAL HIGH SCHOOL OLYMPIAD

2021

Dear Olympiad Learner,

Thank you for entering the Proverto National High School Olympiad.

Proverto Educational Publishers designed this guide to help you prepare for the National Olympiad.

The guide consist of Olympiad Past Papers Round One and Round Two, 2020.

Study Tip:

Print the Red Answer Sheet provided or use a pen and paper to answer all questions, for example Section A, Question 1. A (answer A)

A memo is included for each question paper.

We hope this guide will help you prepare for the exams this year. The papers are 100 % aligned to the latest Curriculum.

Proverto designed online, interactive self tests (past papers) so that you can familiarise yourself with the olympiad exam papers.

Visit the website: www.proverto.co.za for more information and old past papers.

If you have any queries email your request to: school@proverto.co.za

Good luck with your studies preparing for the Olympiad!

Best wishes,
The Organiser,

PROVERTO
Educational Publishers • Opvoedkundige Uitgewers

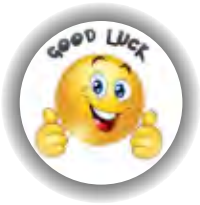

Follow us on FACEBOOK for Olympiad Updates
www.facebook.com/Proverto

NELSON MANDELA UNIVERSITY

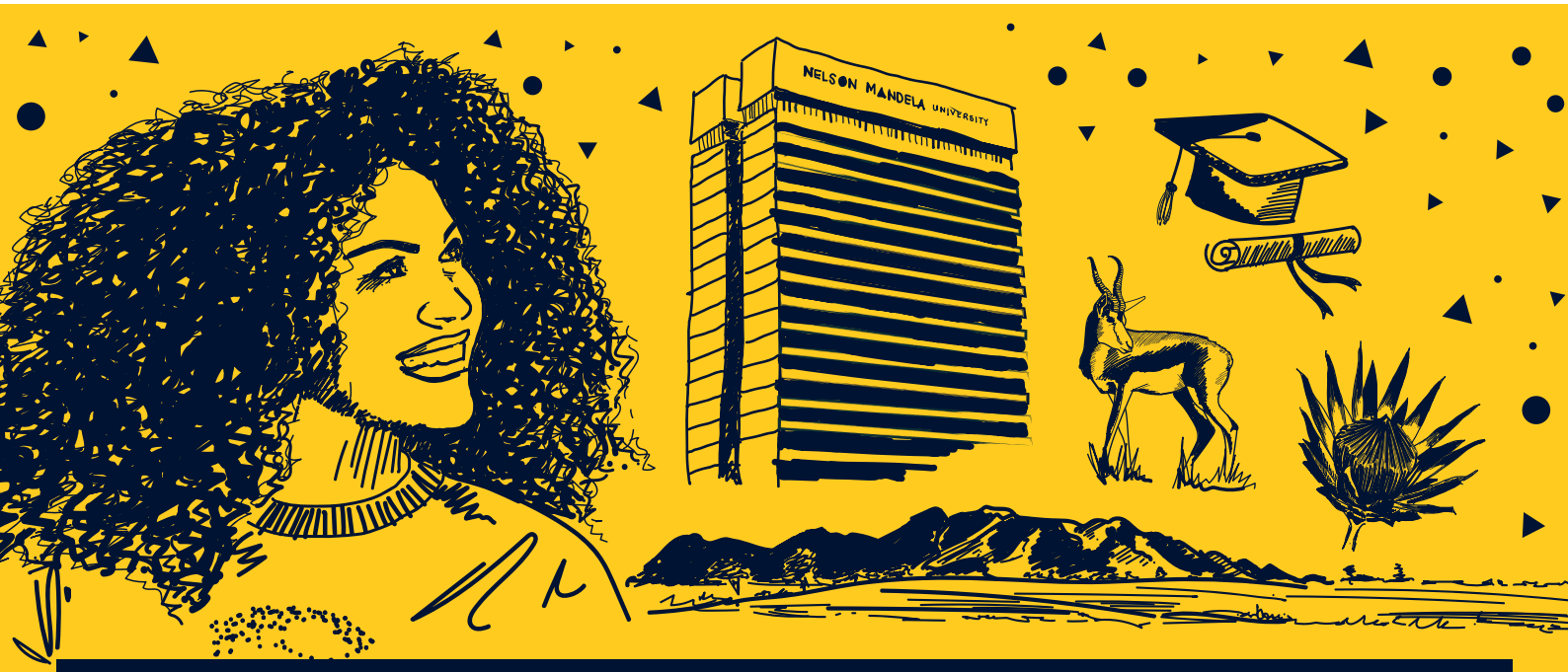

Change the World by applying for a qualification in one of the following study field:

Accounting • Advertising • Afrikaans • Agricultural Management • Analytical Chemistry • Anthropology • Applied Design • Applied Mathematics • Architectural Technology • Architecture • Art • Auditing • Biochemistry • Biokinetics • Botany • Broadcasting • Building • Business Management • Business Studies • Ceramic Design • Chemistry • Criminal Justice • Civil Engineering • Clinical Psychology • Computer Science • Communication Networks (IT) • Conservation Biology • Construction Economics • Construction Management • Construction Studies • Counselling Psychology • Chemical Process Technology • Development Studies • Dietetics • Economics • Ecology • Education • Electrical Engineering • English • Environmental Health • Environmental Management • Emergency Medical Care (Paramedic) • Fashion • Financial Accounting • Financial Planning • Fine Art • Foundation Phase Teaching • Forestry • French • FET Teaching • Game Ranch Management • Geography • Geology • Graphic Design • History • Hospitality Management • Human Movement Science • Human Resource Management • Human Settlement Development • Industrial Psychology • Industrial Engineering • Information Systems • Information Technology • Inorganic Chemistry • Interior Design • Internal Auditing • Inventory Management • Intermediate Phase Teaching • isiXhosa • Journalism • Language & Literature • Law • Logistics • Management • Marine Biology • Marine Engineering • Marketing • Mathematics • Mechanical Engineering • Mechatronics • Media, Communication & Culture • Microbiology • Music • Music Education • Medical Laboratory Science • Medicine & Surgery • Nature Conservation • Nursing • Operations Management • Painting • Pharmacy • Philosophy • Physiology • Photography • Physics • Political Studies • Polymer Technology • Psychology • Public Administration • Public Management • Public Relations Management • Quality Management • Quantity Surveying • Radiography (Diagnostic) • Restoration Ecology • Renewable Energy • Sculpture • Senior Phase Teaching • Social Work • Sociology • Software Development • Sport Management • Sport Science • Statistics • Support Services (IT) • Taxation • Textile Design & Technology • Tourism • Transport Economics • User Support Services (IT) • Veldfire Management • Visual Arts • Wood Technology • Youth Work • Zoology

Change the World

T 041 504 1111
E info@mandela.ac.za

myfuture.mandela.ac.za

PROVERTO NATIONAL OLYMPIAD

PROVERTO
Educational Publishers • Opvoedkundige Uitgewers

INSTRUCTIONS

- Use an HB pencil only
- Colour a circle completely
- Erase any faulty marks completely
- Do not make any stray marks on this form
- Do not fold, tear or damage this form

CORRECT MARK

●

INCORRECT MARKS

✓ ✗ ◒ ◔

SURNAME

FIRST NAME INITIALS

SCHOOL NAME

TODAY'S DATE			
DAY	MONTH	YEAR	
0 0	0 0	0 0	0 0
1 1	1 1	1 1	1 1
2 2		2 2	2 2
3 3		3 3	3 3
	4	4 4	4 4
	5	5 5	5 5
	6	6 6	6 6
	7	7 7	7 7
	8	8 8	8 8
	9	9 9	9 9

SCHOOL CODE
0 0 0
1 1 1
2 2 2
3 3 3
4 4 4
5 5 5
6 6 6
7 7 7
8 8 8
9 9 9

DATE OF BIRTH			
DAY	MONTH	YEAR	
0 0	0 0	0 0	0 0
1 1	1 1	1 1	1 1
2 2		2 2	2 2
3 3		3 3	3 3
	4	4 4	4 4
	5	5 5	5 5
	6	6 6	6 6
	7	7 7	7 7
	8	8 8	8 8
	9	9 9	9 9

CELLPHONE NUMBER									
0	0	0	0	0	0	0	0	0	0
1	1	1	1	1	1	1	1	1	1
2	2	2	2	2	2	2	2	2	2
3	3	3	3	3	3	3	3	3	3
4	4	4	4	4	4	4	4	4	4
5	5	5	5	5	5	5	5	5	5
6	6	6	6	6	6	6	6	6	6
7	7	7	7	7	7	7	7	7	7
8	8	8	8	8	8	8	8	8	8
9	9	9	9	9	9	9	9	9	9

RACE	
Asian	○
Black	○
Coloured	○
Indian	○
White	○
Other	○

GRADE	
Grade 10	○
Grade 11	○
Grade 12	○

GENDER	
Female	○
Male	○

EMAIL

Select the subject/s that you are answering (Mark all that apply)	Accounting ○	Business Studies ○	Economics ○

ACCOUNTING

1 Ⓐ Ⓑ Ⓒ Ⓓ Ⓔ	6 Ⓐ Ⓑ Ⓒ Ⓓ Ⓔ	11 Ⓐ Ⓑ Ⓒ Ⓓ Ⓔ	16 Ⓐ Ⓑ Ⓒ Ⓓ Ⓔ	21 Ⓐ Ⓑ Ⓒ Ⓓ Ⓔ	26 Ⓐ Ⓑ Ⓒ Ⓓ Ⓔ
2 Ⓐ Ⓑ Ⓒ Ⓓ Ⓔ	7 Ⓐ Ⓑ Ⓒ Ⓓ Ⓔ	12 Ⓐ Ⓑ Ⓒ Ⓓ Ⓔ	17 Ⓐ Ⓑ Ⓒ Ⓓ Ⓔ	22 Ⓐ Ⓑ Ⓒ Ⓓ Ⓔ	27 Ⓐ Ⓑ Ⓒ Ⓓ Ⓔ
3 Ⓐ Ⓑ Ⓒ Ⓓ Ⓔ	8 Ⓐ Ⓑ Ⓒ Ⓓ Ⓔ	13 Ⓐ Ⓑ Ⓒ Ⓓ Ⓔ	18 Ⓐ Ⓑ Ⓒ Ⓓ Ⓔ	23 Ⓐ Ⓑ Ⓒ Ⓓ Ⓔ	28 Ⓐ Ⓑ Ⓒ Ⓓ Ⓔ
4 Ⓐ Ⓑ Ⓒ Ⓓ Ⓔ	9 Ⓐ Ⓑ Ⓒ Ⓓ Ⓔ	14 Ⓐ Ⓑ Ⓒ Ⓓ Ⓔ	19 Ⓐ Ⓑ Ⓒ Ⓓ Ⓔ	24 Ⓐ Ⓑ Ⓒ Ⓓ Ⓔ	29 Ⓐ Ⓑ Ⓒ Ⓓ Ⓔ
5 Ⓐ Ⓑ Ⓒ Ⓓ Ⓔ	10 Ⓐ Ⓑ Ⓒ Ⓓ Ⓔ	15 Ⓐ Ⓑ Ⓒ Ⓓ Ⓔ	20 Ⓐ Ⓑ Ⓒ Ⓓ Ⓔ	25 Ⓐ Ⓑ Ⓒ Ⓓ Ⓔ	30 Ⓐ Ⓑ Ⓒ Ⓓ Ⓔ

BUSINESS STUDIES

1 Ⓐ Ⓑ Ⓒ Ⓓ Ⓔ	6 Ⓐ Ⓑ Ⓒ Ⓓ Ⓔ	11 Ⓐ Ⓑ Ⓒ Ⓓ Ⓔ	16 Ⓐ Ⓑ Ⓒ Ⓓ Ⓔ	21 Ⓐ Ⓑ Ⓒ Ⓓ Ⓔ	26 Ⓐ Ⓑ Ⓒ Ⓓ Ⓔ
2 Ⓐ Ⓑ Ⓒ Ⓓ Ⓔ	7 Ⓐ Ⓑ Ⓒ Ⓓ Ⓔ	12 Ⓐ Ⓑ Ⓒ Ⓓ Ⓔ	17 Ⓐ Ⓑ Ⓒ Ⓓ Ⓔ	22 Ⓐ Ⓑ Ⓒ Ⓓ Ⓔ	27 Ⓐ Ⓑ Ⓒ Ⓓ Ⓔ
3 Ⓐ Ⓑ Ⓒ Ⓓ Ⓔ	8 Ⓐ Ⓑ Ⓒ Ⓓ Ⓔ	13 Ⓐ Ⓑ Ⓒ Ⓓ Ⓔ	18 Ⓐ Ⓑ Ⓒ Ⓓ Ⓔ	23 Ⓐ Ⓑ Ⓒ Ⓓ Ⓔ	28 Ⓐ Ⓑ Ⓒ Ⓓ Ⓔ
4 Ⓐ Ⓑ Ⓒ Ⓓ Ⓔ	9 Ⓐ Ⓑ Ⓒ Ⓓ Ⓔ	14 Ⓐ Ⓑ Ⓒ Ⓓ Ⓔ	19 Ⓐ Ⓑ Ⓒ Ⓓ Ⓔ	24 Ⓐ Ⓑ Ⓒ Ⓓ Ⓔ	29 Ⓐ Ⓑ Ⓒ Ⓓ Ⓔ
5 Ⓐ Ⓑ Ⓒ Ⓓ Ⓔ	10 Ⓐ Ⓑ Ⓒ Ⓓ Ⓔ	15 Ⓐ Ⓑ Ⓒ Ⓓ Ⓔ	20 Ⓐ Ⓑ Ⓒ Ⓓ Ⓔ	25 Ⓐ Ⓑ Ⓒ Ⓓ Ⓔ	30 Ⓐ Ⓑ Ⓒ Ⓓ Ⓔ

ECONOMICS

1 Ⓐ Ⓑ Ⓒ Ⓓ Ⓔ	6 Ⓐ Ⓑ Ⓒ Ⓓ Ⓔ	11 Ⓐ Ⓑ Ⓒ Ⓓ Ⓔ	16 Ⓐ Ⓑ Ⓒ Ⓓ Ⓔ	21 Ⓐ Ⓑ Ⓒ Ⓓ Ⓔ	26 Ⓐ Ⓑ Ⓒ Ⓓ Ⓔ
2 Ⓐ Ⓑ Ⓒ Ⓓ Ⓔ	7 Ⓐ Ⓑ Ⓒ Ⓓ Ⓔ	12 Ⓐ Ⓑ Ⓒ Ⓓ Ⓔ	17 Ⓐ Ⓑ Ⓒ Ⓓ Ⓔ	22 Ⓐ Ⓑ Ⓒ Ⓓ Ⓔ	27 Ⓐ Ⓑ Ⓒ Ⓓ Ⓔ
3 Ⓐ Ⓑ Ⓒ Ⓓ Ⓔ	8 Ⓐ Ⓑ Ⓒ Ⓓ Ⓔ	13 Ⓐ Ⓑ Ⓒ Ⓓ Ⓔ	18 Ⓐ Ⓑ Ⓒ Ⓓ Ⓔ	23 Ⓐ Ⓑ Ⓒ Ⓓ Ⓔ	28 Ⓐ Ⓑ Ⓒ Ⓓ Ⓔ
4 Ⓐ Ⓑ Ⓒ Ⓓ Ⓔ	9 Ⓐ Ⓑ Ⓒ Ⓓ Ⓔ	14 Ⓐ Ⓑ Ⓒ Ⓓ Ⓔ	19 Ⓐ Ⓑ Ⓒ Ⓓ Ⓔ	24 Ⓐ Ⓑ Ⓒ Ⓓ Ⓔ	29 Ⓐ Ⓑ Ⓒ Ⓓ Ⓔ
5 Ⓐ Ⓑ Ⓒ Ⓓ Ⓔ	10 Ⓐ Ⓑ Ⓒ Ⓓ Ⓔ	15 Ⓐ Ⓑ Ⓒ Ⓓ Ⓔ	20 Ⓐ Ⓑ Ⓒ Ⓓ Ⓔ	25 Ⓐ Ⓑ Ⓒ Ⓓ Ⓔ	30 Ⓐ Ⓑ Ⓒ Ⓓ Ⓔ

Designed and printed by CSX 011 663 9300 **CSX861** **04/2019**

PERIODIC TABLE OF THE ELEMENTS

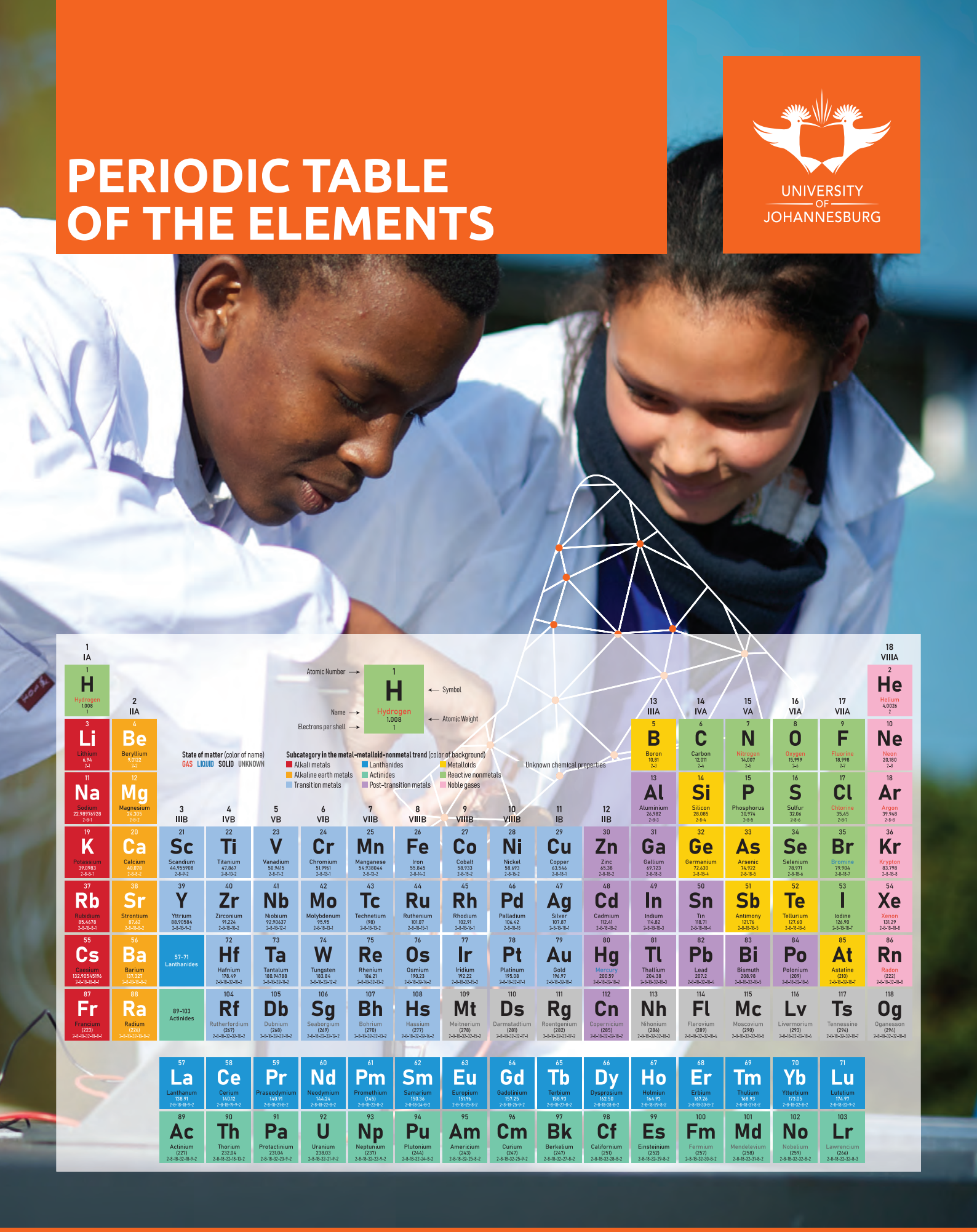

UNIVERSITY OF JOHANNESBURG

Atomic Number → 1 H ← Symbol
Name → Hydrogen ← Atomic Weight
Electrons per shell → 1.008 1

State of matter (color of name)
GAS LIQUID SOLID UNKNOWN

Subcategory in the metal-metalloid-nonmetal trend (color of background)
- Alkali metals
- Alkaline earth metals
- Transition metals
- Lanthanides
- Actinides
- Post-transition metals
- Metalloids
- Reactive nonmetals
- Noble gases

Unknown chemical properties

1 IA	2 IIA	3 IIIB	4 IVB	5 VB	6 VIB	7 VIIB	8 VIIIB	9 VIIIB	10 VIIIB	11 IB	12 IIB	13 IIIA	14 IVA	15 VA	16 VIA	17 VIIA	18 VIIIA
1 H Hydrogen 1.008 1																	2 He Helium 4.0026 2
3 Li Lithium 6.94 2-1	4 Be Beryllium 9.0122 2-2											5 B Boron 10.81 2-3	6 C Carbon 12.011 2-4	7 N Nitrogen 14.007 2-5	8 O Oxygen 15.999 2-6	9 F Fluorine 18.998 2-7	10 Ne Neon 20.180 2-8
11 Na Sodium 22.98976928 2-8-1	12 Mg Magnesium 24.305 2-8-2											13 Al Aluminium 26.982 2-8-3	14 Si Silicon 28.085 2-8-4	15 P Phosphorus 30.974 2-8-5	16 S Sulfur 32.06 2-8-6	17 Cl Chlorine 35.45 2-8-7	18 Ar Argon 39.948 2-8-8
19 K Potassium 39.0983 2-8-8-1	20 Ca Calcium 40.078 2-8-8-2	21 Sc Scandium 44.955908 2-8-9-2	22 Ti Titanium 47.867 2-8-10-2	23 V Vanadium 50.9415 2-8-11-2	24 Cr Chromium 51.9961 2-8-13-1	25 Mn Manganese 54.938044 2-8-13-2	26 Fe Iron 55.845 2-8-14-2	27 Co Cobalt 58.933 2-8-15-2	28 Ni Nickel 58.693 2-8-16-2	29 Cu Copper 63.546 2-8-18-1	30 Zn Zinc 65.38 2-8-18-2	31 Ga Gallium 69.723 2-8-18-3	32 Ge Germanium 72.630 2-8-18-4	33 As Arsenic 74.922 2-8-18-5	34 Se Selenium 78.971 2-8-18-6	35 Br Bromine 79.904 2-8-18-7	36 Kr Krypton 83.798 2-8-18-8
37 Rb Rubidium 85.4678 2-8-18-8-1	38 Sr Strontium 87.62 2-8-18-8-2	39 Y Yttrium 88.90584 2-8-18-9-2	40 Zr Zirconium 91.224 2-8-18-10-2	41 Nb Niobium 92.90637 2-8-18-12-1	42 Mo Molybdenum 95.95 2-8-18-13-1	43 Tc Technetium (98) 2-8-18-13-2	44 Ru Ruthenium 101.07 2-8-18-15-1	45 Rh Rhodium 102.91 2-8-18-16-1	46 Pd Palladium 106.42 2-8-18-18	47 Ag Silver 107.87 2-8-18-18-1	48 Cd Cadmium 112.41 2-8-18-18-2	49 In Indium 114.82 2-8-18-18-3	50 Sn Tin 118.71 2-8-18-18-4	51 Sb Antimony 121.76 2-8-18-18-5	52 Te Tellurium 127.60 2-8-18-18-6	53 I Iodine 126.90 2-8-18-18-7	54 Xe Xenon 131.29 2-8-18-18-8
55 Cs Caesium 132.90545196 2-8-18-18-8-1	56 Ba Barium 137.327 2-8-18-18-8-2	57–71 Lanthanides	72 Hf Hafnium 178.49 2-8-18-32-10-2	73 Ta Tantalum 180.94788 2-8-18-32-11-2	74 W Tungsten 183.84 2-8-18-32-12-2	75 Re Rhenium 186.21 2-8-18-32-13-2	76 Os Osmium 190.23 2-8-18-32-14-2	77 Ir Iridium 192.22 2-8-18-32-15-2	78 Pt Platinum 195.08 2-8-18-32-17-1	79 Au Gold 196.97 2-8-18-32-18-1	80 Hg Mercury 200.59 2-8-18-32-18-2	81 Tl Thallium 204.38 2-8-18-32-18-3	82 Pb Lead 207.2 2-8-18-32-18-4	83 Bi Bismuth 208.98 2-8-18-32-18-5	84 Po Polonium (209) 2-8-18-32-18-6	85 At Astatine (210) 2-8-18-32-18-7	86 Rn Radon (222) 2-8-18-32-18-8
87 Fr Francium (223) 2-8-18-32-18-8-1	88 Ra Radium (226) 2-8-18-32-18-8-2	89–103 Actinides	104 Rf Rutherfordium (267) 2-8-18-32-32-10-2	105 Db Dubnium (268) 2-8-18-32-32-11-2	106 Sg Seaborgium (269) 2-8-18-32-32-12-2	107 Bh Bohrium (270) 2-8-18-32-32-13-2	108 Hs Hassium (277) 2-8-18-32-32-14-2	109 Mt Meitnerium (278) 2-8-18-32-32-15-2	110 Ds Darmstadtium (281) 2-8-18-32-32-17-1	111 Rg Roentgenium (282) 2-8-18-32-32-17-2	112 Cn Copernicium (285) 2-8-18-32-32-18-2	113 Nh Nihonium (286) 2-8-18-32-32-18-3	114 Fl Flerovium (289) 2-8-18-32-32-18-4	115 Mc Moscovium (290) 2-8-18-32-32-18-5	116 Lv Livermorium (293) 2-8-18-32-32-18-6	117 Ts Tennessine (294) 2-8-18-32-32-18-7	118 Og Oganesson (294) 2-8-18-32-32-18-8

57 La Lanthanum 138.91 2-8-18-18-9-2	58 Ce Cerium 140.12 2-8-18-19-9-2	59 Pr Praseodymium 140.91 2-8-18-21-8-2	60 Nd Neodymium 144.24 2-8-18-22-8-2	61 Pm Promethium (145) 2-8-18-23-8-2	62 Sm Samarium 150.36 2-8-18-24-8-2	63 Eu Europium 151.96 2-8-18-25-8-2	64 Gd Gadolinium 157.25 2-8-18-25-9-2	65 Tb Terbium 158.93 2-8-18-27-8-2	66 Dy Dysprosium 162.50 2-8-18-28-8-2	67 Ho Holmium 164.93 2-8-18-29-8-2	68 Er Erbium 167.26 2-8-18-30-8-2	69 Tm Thulium 168.93 2-8-18-31-8-2	70 Yb Ytterbium 173.05 2-8-18-32-8-2	71 Lu Lutetium 174.97 2-8-18-32-9-2
89 Ac Actinium (227) 2-8-18-32-18-9-2	90 Th Thorium 232.04 2-8-18-32-18-10-2	91 Pa Protactinium 231.04 2-8-18-32-20-9-2	92 U Uranium 238.03 2-8-18-32-21-9-2	93 Np Neptunium (237) 2-8-18-32-22-9-2	94 Pu Plutonium (244) 2-8-18-32-24-8-2	95 Am Americium (243) 2-8-18-32-25-8-2	96 Cm Curium (247) 2-8-18-32-25-9-2	97 Bk Berkelium (247) 2-8-18-32-27-8-2	98 Cf Californium (251) 2-8-18-32-28-8-2	99 Es Einsteinium (252) 2-8-18-32-29-8-2	100 Fm Fermium (257) 2-8-18-32-30-8-2	101 Md Mendelevium (258) 2-8-18-32-31-8-2	102 No Nobelium (259) 2-8-18-32-32-8-2	103 Lr Lawrencium (266) 2-8-18-32-32-8-3

A leader on our continent. **UJ. Fourth in South Africa.**
Fifth in Africa: Quacquarelli Symonds (QS) World University Rankings.
For more information, visit future.uj.mobi

The Future
Reimagined

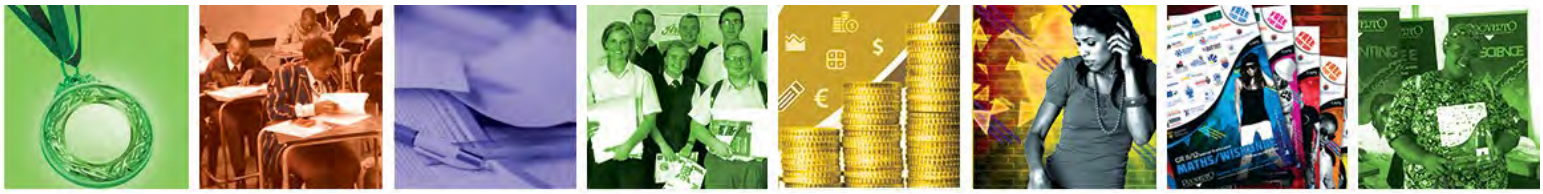

PROVERTO

Educational Publishers • Opvoedkundige Uitgewers

Proverto National Olympiad 2020

Grade 10 - Round 1

Instructions to Candidates:

1. Make sure you have the correct paper for your grade.
2. The question paper consists of 3 sections with 30 multiple choice questions per section: Section A – Accounting; Section B – Business Studies; and Section C – Economics. You can choose which sections you want to complete. *(You can write 1, 2 or all 3 sections.)*
3. The answer sheet has 3 sections. Please answer the section on the space provided for the subject; Example if you are answering the Accounting questions you must mark the correct answer in the Accounting block on the answer sheet. Each section will be marked separately.
4. Each question have 4 possible answers *(A, B, C, or D)*. Only one answer is correct.

CTU training solutions
Private Tertiary Education Provider

For more information sms "Name, Surname and Olympiad" to **41721**

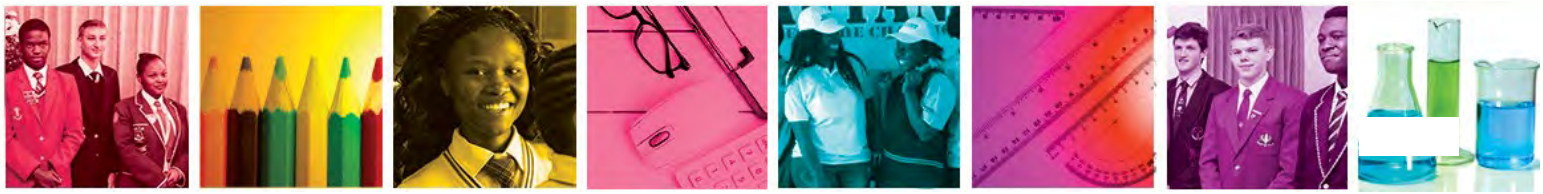

WHEN YOU DARE TO BE **DIFFERENT,** YOUR **FUTURE** CAN BE ANYTHING...

BRILLIANT
INNOVATIVE
creative
ADAPTIVE
VISIONARY
BRIGHT

CREATE, **INNOVATE**, BE A **VISIONARY**, APPLY YOUR **BRILLIANT** MIND, **ADAPT** TO AN EVER-CHANGING WORLD AND IGNITE YOUR **BRIGHT** FUTURE AT DUT.

- FACULTY OF ACCOUNTING & INFORMATICS
- FACULTY OF APPLIED SCIENCES
- FACULTY OF ARTS & DESIGN
- FACULTY OF ENGINEERING & THE BUILT ENVIRONMENT
- FACULTY OF HEALTH SCIENCES
- FACULTY OF MANAGEMENT SCIENCES

WhatsApp DUT Student Admissions

083 445 1282 | 083 446 0459 | 083 454 1495

083 454 3477 | 083 451 6751 | 083 441 3766

Email: info@dut.ac.za. Tel: 031 373 5005

Visit www.dut.ac.za to find out more.

ENVISION2030 transparency • honesty • integrity • respect • accountability fairness • professionalism • commitment • compassion • excellence

At **Durban University of Technology**, opportunity is limitless, with six faculties to choose from and a highly qualified academic team, your future can be anything you want it to be.

@DUT, YOU CAN **CREATE THE FUTURE** YOU WANT!

APPLY TODAY ON **WWW.CAO.AC.ZA** AND FOLLOW THE STEPS BELOW.

1. VISIT WWW.CAO.AC.ZA
2. CLICK ON APPLY
3. YOU CAN SELECT UP TO 6 CHOICES
4. SUBMIT YOUR APPLICATION
5. CHECK YOUR APPLICATION CONFIRMATION
6. TRACK YOUR APPLICATION ON WWW.CAO.AC.ZA

THE WORLD UNIVERSITY RANKINGS 2021 TOP 500

DUT – RANKED IN THE TOP 5 OF ALL SOUTH AFRICAN UNIVERSITIES

DUT
DURBAN UNIVERSITY OF TECHNOLOGY
INYUVESI YASETHEKWINI YEZOBUCHWEPHESHE

@DurbanUniversityofTechnology | Durban University of Technology | DutCampusTv | @dut_official1 | @DUT_Tweets

Basic economic concepts

1. When you study Economics, you are actually looking at:

A the day-to-day activities of people in order to survive.
B ways to increase the net profit of a business.
C how the government can do more in order to satisfy the needs of the people.
D how the participants in the economy satisfy their unlimited wants with limited means.

2. Assume that mustard is on special at the local grocer shop. Although you prefer tomato sauce to mustard, you purchase the mustard. This is a typical example of …

A demand. **B** marginal utility. **C** opportunity costs. **D** scarcity.

3. As a science, Micro-economics studies:

A how the aggregate economy behaves.
B inflation, national income, gross domestic product (GDP), and changes in unemployment.
C what's likely to happen when individuals make certain choices.
D all the participants in the economy.

4. As a result of labour actions, a prominent gold mining company stops total production for a period of three months. This will typically be seen as part of …

A positive economics. **B** normative economics.
C micro-economics. **D** macro-economics.

The economic problem

5. Natural resources can fall outside the realm of scarcity. Which one of the following reasons are NOT correct?

A Anything available in practically infinity supply that can be consumed at zero trade-off of other goods, is not scarce.
B Consumers are indifferent to a resource and may not have any desire to consume it.
C Because consumers are unaware of it, or its potential use has zero utility.
D There is an unlimited supply of a natural resource, and the cost of using it is R0.

6. A product can be described as relatively scarce when it has a/an …

A unlimited supply and unlimited demand.
B limited supply and unlimited demand.
C unlimited supply and limited demand.
D limited supply and limited demand.

7.

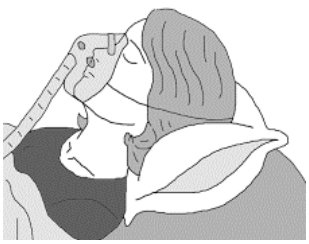

Jane has Covid-19 and can't afford private hospital care. The oxygen supplied to Jane in a state hospital is an example of a/an …

A economic good.
B free good.
C positive good.
D unlimited good.

8.

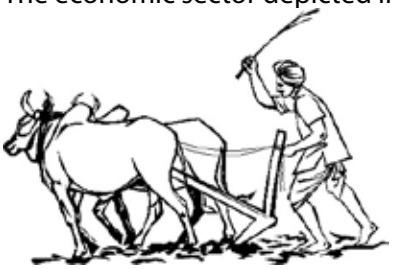

The economic sector depicted in the next picture can best be described as the …

A primary sector.
B secondary sector.
C tertiary sector.
D services sector.

9. Sugar is used by a factory to produce sugar syrup, which is used in manufacturing cold drinks. The sugar can best be described as a/an …

A final good.
B intermediate good.
C consumer good.
D capital good.

10. A rollercoaster ride at a fair can best be described as excludable because:

A many children want to take the ride and there is only limited time to take rides.
B seats on the ride are not limited, and as such are available in great quantities.
C the ride can be enjoyed simultaneously by a limited number of consumers, depending on the number of seats on the ride.
D it is possible to prevent someone who has not paid for it from taking the ride.

The circular flow

11. Trade between sellers in South Africa and buyers in South Africa can be described as …

A foreign trade.
B international trade.
C national trade.
D entrepot trade.

12. In an open economy the _____ sector plays an important role.

A consumer
B producer
C government
D foreign

13. Factor remuneration includes the:

A salaries and wages paid to workers.
B profits of producers and the consumption of households.
C payment for imports to South-Africa.
D expenditure on services provided by government.

14. Which one of the following is correct with regards to closed economies?

A A closed economy is one that has limited trading activity with outside economies.
B The purpose of a closed economy is to provide domestic consumers with everything they need from within the country's borders.
C Maintaining a closed economy is relatively easy in modern society, because raw materials, such as crude oil, does not play a vital role as input to final goods as in the past.
D When a government imposes quotas, subsidies and tariffs, it increases import and export activities.

15.

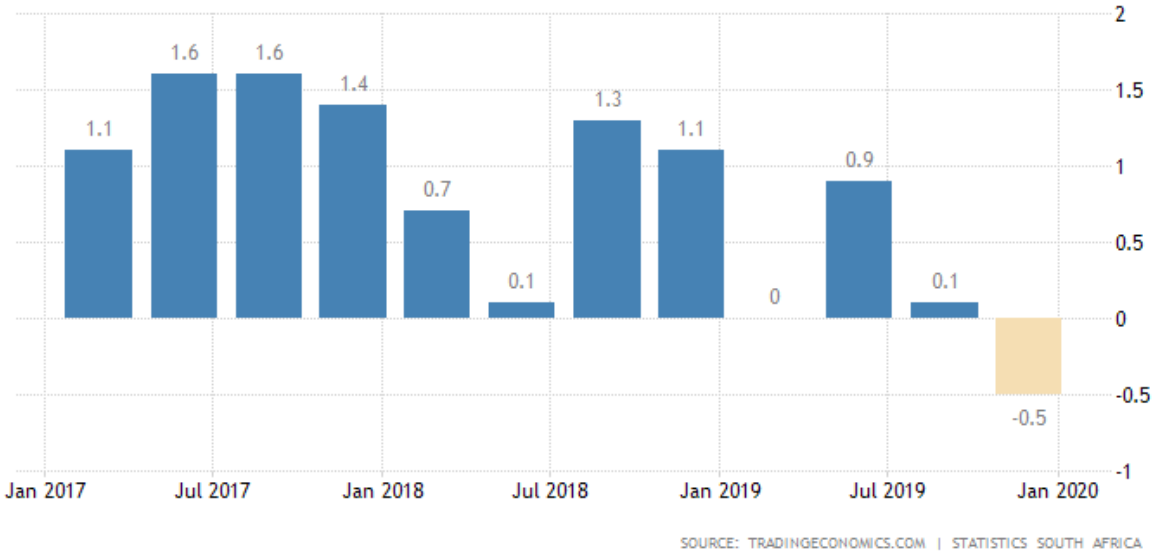

Study the following graph indicating the South African annual GDP growth rate.

Source: https://tradingeconomics.com/south-africa/gdp-growth-annual

This graph indicates:

A a mainly positive economic growth rate for South Africa.
B that unemployment is decreasing.
C that the inflation rate increased and that deflation has settled in Jan 2020.
D that imports are less than exports for the period Jan 2017 to Jan 2020.

16. In an article on www.sanews.goc.za (30 April 2019), SARS stated that they are embarking on strategic initiatives in an effort to curb revenue leakages emanating from illegal and unethical practices in the illicit economy. These leakages are mainly the result of:

A exporting illicit products and consumer expenditure on these goods.
B foreign investments, consumer expenditure on local goods, and lower than average factor of production remuneration.
C investments, government expenditure, and increased exports of illicit goods.
D losses in excise revenue due to a global increase in the manufacturing, supply and sale of illicit excisable products.

17.

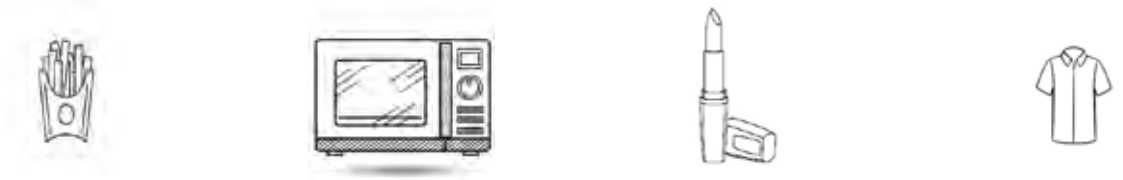

Which one of the following is an example of semi-durable consumer goods?

A **B** **C** **D**

18. According to the International Monetary Fund, the United States is the world's largest economy, followed by China and Japan. This fact is based on:

A the number of goods and services produced in each of these countries during a year.
B the GNP of each of these countries.
C the value of all goods and services produced over a specific time period within each country's borders.
D calculations using a price-deflator in order to calculate the value of total imports and exports of these countries.

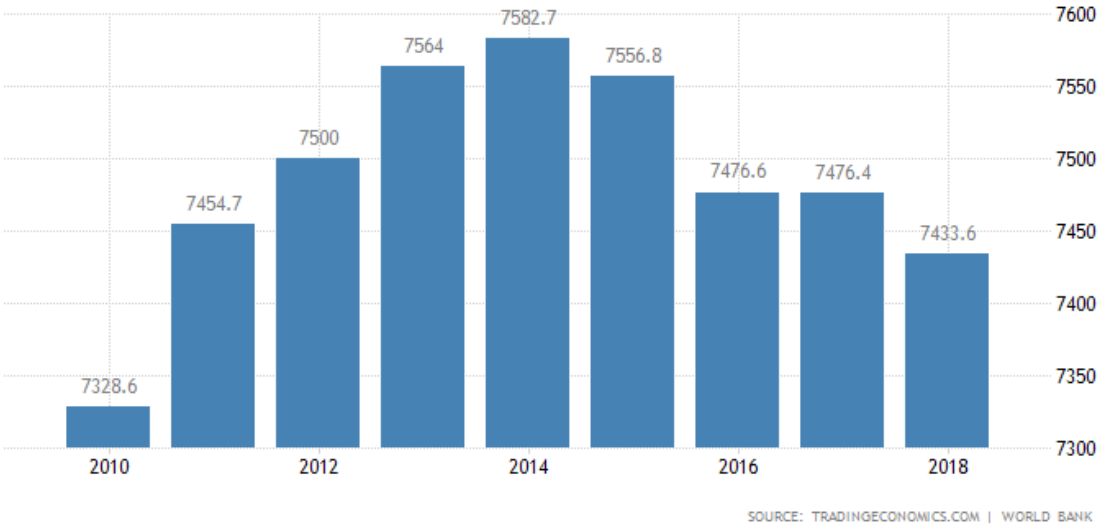

Study the following graph showing the South Africa GDP per capita and answer questions 19 to 21.

Source: https://tradingeconomics.com/south-africa/gdp-per-capita

19. The percentage change in GDP from 2015 to 2016 is …

A -1.06%. **B** -1.07%. **C** +1.06%. **D** +1.07%.

20. The GDP per capita is obtained by:

A ignoring the influence of the foreign sector on the GDP.
B using a price-deflator to eliminate the effect of inflation on the GDP.
C subtracting imports and adding exports to the GDP.
D dividing the country's gross domestic product by the total population.

21. In this graph:

A South Africans are worse off in 2018 than in 2010.
B there is a decrease in the economic production value that can be attributed to each individual citizen between 2017 and 2018.
C there is an overall increase in the number of goods and services available for consumption, which leads to economic development.
D the fluctuations in the GDP per capita are the result of higher prices and costs.

22. The definition of a business cycle has certain important implications. Which one of the following best describes a business cycle?

A Fluctuations in micro-economic variables like demand and supply.
B Short-term cyclical movements in GDP per capita.
C The periodic but irregular up-and-down movements in economic activitis.
D Non-regular or non-repeating cycles of economic activities.

Study the following illustration of a business cycle and answer questions 23 to 25.

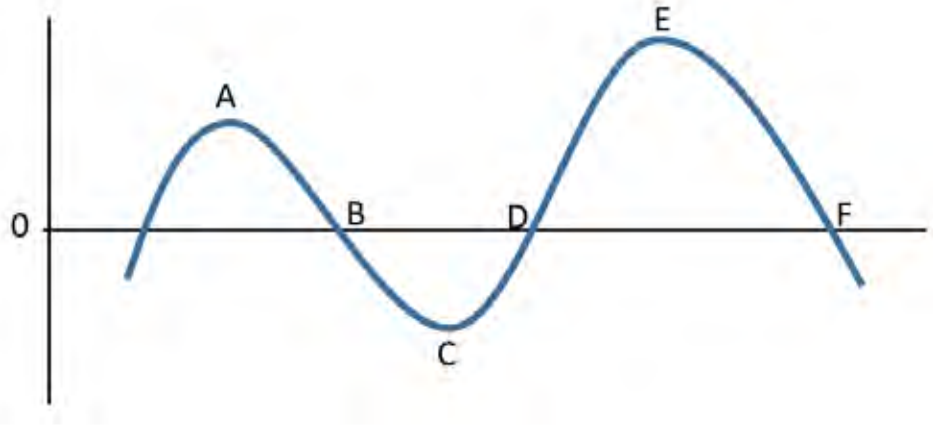

23. Which points indicate a positive economic growth at a decreasing rate?

A AB **B** BC **C** CD **D** DE

24. Between which points will the economy be in a revival?

A AB **B** BC **C** CD **D** DE

25. Between points AC on the business cycle, the economy can best be described as being in a …

A recession. **B** depression. **C** revival. **D** boom.

26. Which one of the following indicators will have a huge effect on the real economic growth in South Africa?

A Gold mining, building plans passed and buildings completed, as well as inflation.
B Mining, retail and wholesale sales, electric current generated.
C Consumer expenditure, primary sector contribution, number of new vehicles sold.
D Building plans passed and buildings completed, services rendered and exports.

27. Which one of the following is NOT typical of a recession phase?

A The demand of firms and households for goods and services start to fall.
B New industries are set up because starting costs are low.
C Unsold goods pile up because of low household demand.
D Output and employment levels are reduced.

28. Which ONE of the following holds TRUE during a phase of prosperity in the economy?

A Income, employment, output, and price level tend to decrease.
B A rise in aggregate demand and cost leads to a decrease in both investment and price level.
C Existing capacity of plants is underutilised.
D Scarcity of resources leads to rising cost.

29. A leading indicator of economic activities can best be described as an indicator that signals the economy or market's direction …

A in advance.
B after it has occurred.
C as it occurs.
D at its lowest point.

www.lucem.co.za

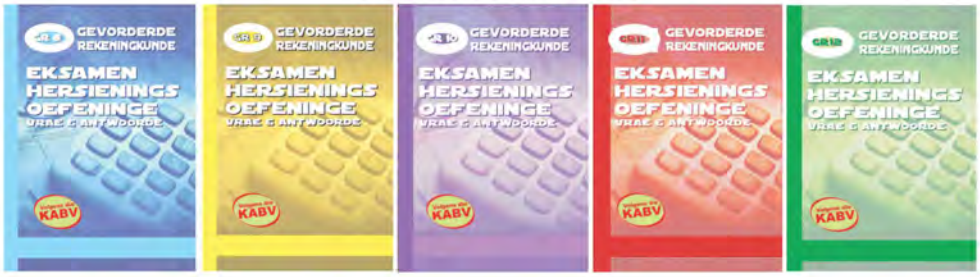

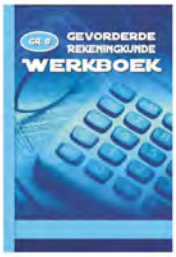

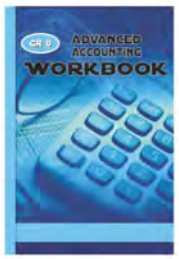

INPERKING - GEEN PROBLEEM!!

Rekeningkunde lesse by jou huis op jou rekenaar.
ALLE TEORIE, VOORBEELDE, OEFENINGE WORD IN DETAIL VERDUIDELIK

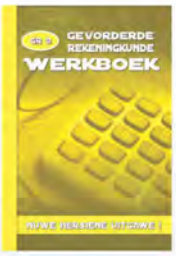

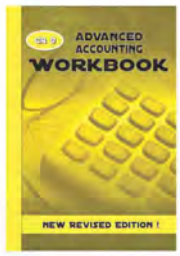

Rekeningkunde lesse op USB met werkboek - Graad 8 tot 12

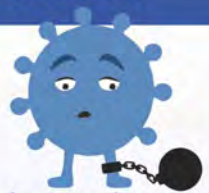

Geen rede om jou huis te verlaat nie!!!
No reason to leave your home!!!

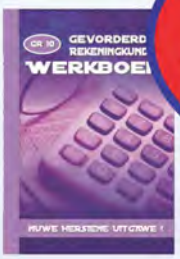

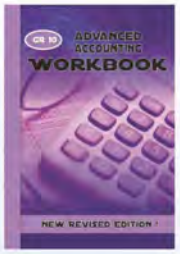

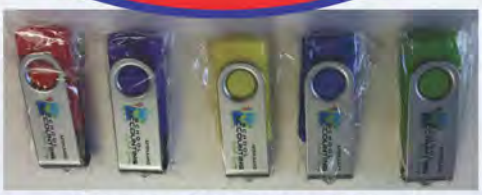

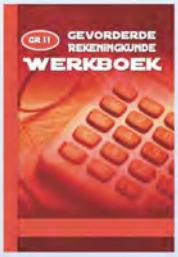

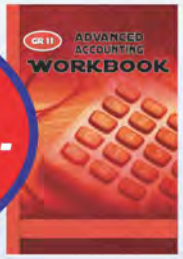

Gevorderde Rekeningkunde werkboeke
Lesse op USB stokkie
Eksamenhersieningsboeke
Wiskunde oefeninge Gr 11 & 12 op 'n USB stokkie
Advanced Accounting workbooks
Lessons on a USB stick
Examination revision books
Mathematics exercises Gr 11 & 12 on USB stick

Accounting lessons on USB stick with workbook - Gr 8 to 12

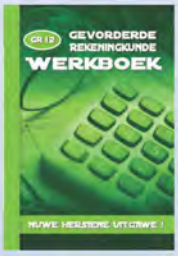

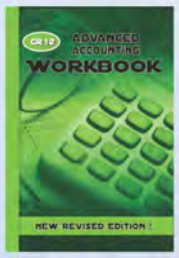

LOCKDOWN - NO PROBLEM!!

Accounting lessons at home on your PC
ALL THEORY, SAMPLES, AND EXERCISES EXPLAINED IN DETAIL.

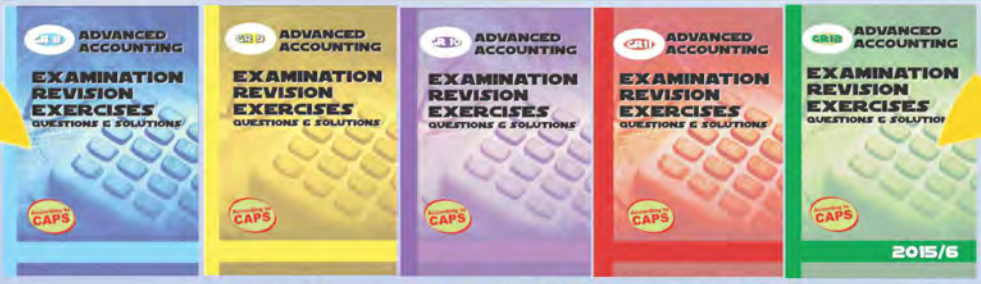

carl@lucem.co.za 083 235 48148

LUCEM PUBLISHERS

www.lucem.co.za

LUCEM PUBLISHERS

higher education & training

Department:
Higher Education and Training
REPUBLIC OF SOUTH AFRICA

Tshwane South TVET College

"achieve the future"

Courses offered at Tshwane South TVET College are:

NATIONAL CERTIFICATE VOCATIONAL - NC (V)

*L2 – L4

- Information Technology & Computer Science
- Hospitality
- Tourism
- Civil Engineering & Building Construction
- Electrical Infrastructure Construction
- Engineering & Related Design
- Office Administration
- Finance Economics & Accounting

Pre-learning Programme

- PLP – Pre Learning Programme

REPORT 191: GENERAL STUDIES

*N4 – N6

- First Introductory N4 - Business Studies (compulsory)
- Management Assistant
- Financial Management

REPORT 191: NATURAL SCIENCE (ENGINEERING STUDIES)

*N1 – N6

- Electrical, Mechanical & Civil Engineering

SKILLS PROGRAMMES, LEGACY TRADES & SHORT COURSES

- Fibre-processing and Manufacturing (formerly known as clothing production)
- Process Instrumentation, Electronics
- Civil
- Cosmetology
- Mechanical
- Automotive
- Electrical

GANDHI MANDELA CENTRE OF SPECIALIZATION FOR ARTISAN SKILLS (Pretoria West Campus)

Centre of specialization courses at Pretoria West Campus are:

- Electrician
- Boilermaking
- Mechanical Fitter
- Millwright

CENTRE OF SPECIALIZATION COURSE AT CENTURION CAMPUS IS:

- Fitting and Turning

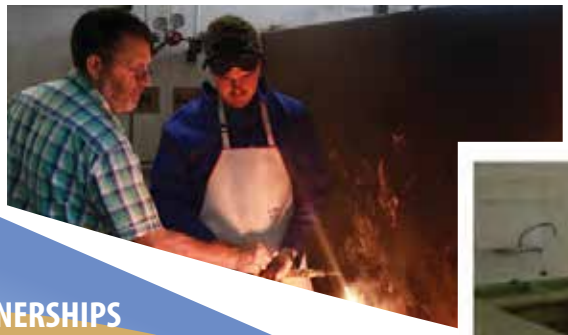

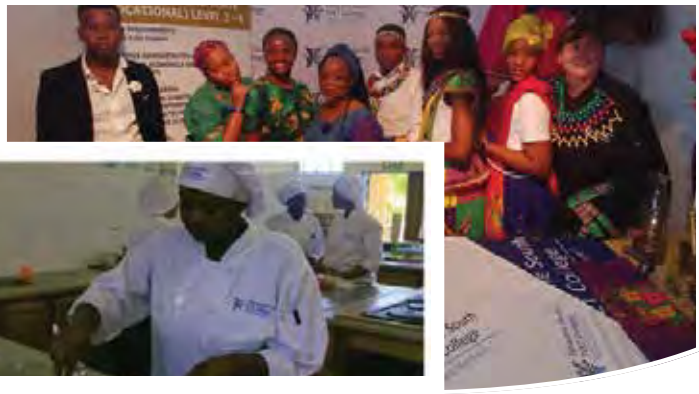

LEARNERSHIPS

- As determined by funders

For more info visit our website:
www.tsc.edu.za

CONTACT DETAILS

General enquiries: 012 401 5000

Email: info@tsc.edu.za

Follow us on social pages

Facebook: Tshwane South TVET College Instagram: @tsc_vet Twitter: @tsc_tvet Youtube: Tshwane South TVET College

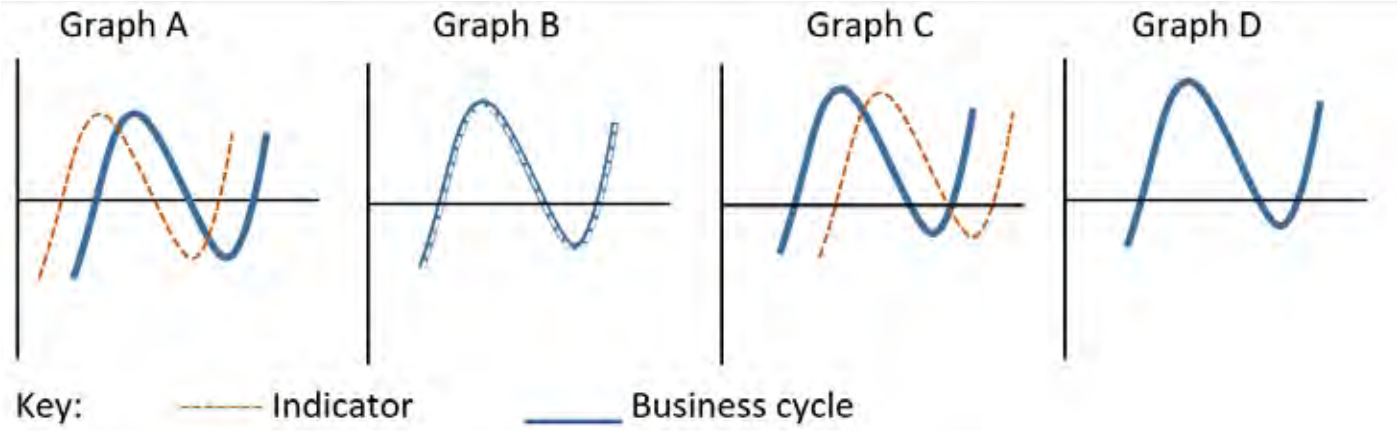

Study the following graphical representation of economic indicators and business cycles and answer question 30.

30. Which graph indicates a leading indicator?

A Graph A
B Graph B
C Graph C
D Graph D

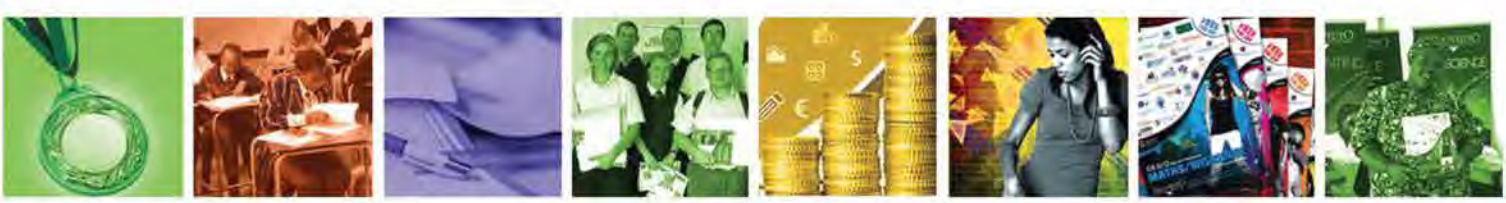

PROVERTO

Educational Publishers • Opvoedkundige Uitgewers

SAICA

Subject Content Sponsor
2020 Caps Aligned

Proverto National Olympiad 2020

GRADE 10 ROUND TWO

Instructions to Candidates:

1. Make sure you have the correct paper for your grade.
2. The question paper consists of 3 sections with 30 multiple choice questions per section: Section A – Accounting; Section B – Business Studies; and Section C – Economics. You can choose which sections you want to complete. *(You can write 1, 2 or all 3 sections.)*
3. The answer sheet has 3 sections. Please answer the section on the space provided for the subject; Example if you are answering the Accounting questions you must mark the correct answer in the Accounting block on the answer sheet. Each section will be marked separately.
4. Each question have 4 possible answers *(A, B, C, or D)*. Only one answer is correct.

Olympiad Gold Sponsor

CTU training solutions

www.ctutraining.ac.za

For more information
SMS "Name, Surname and Olympiad" to 41721

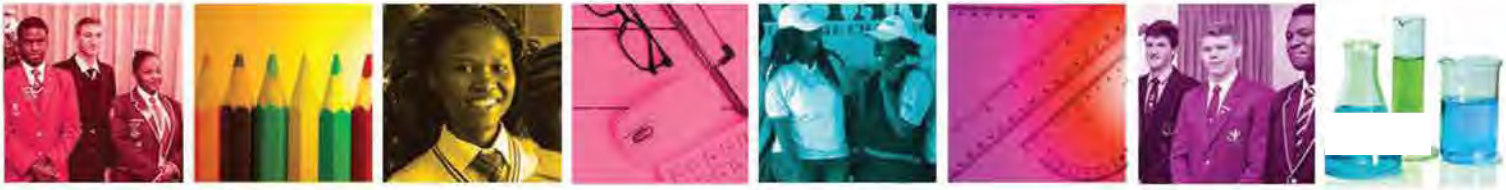

PROVERTO EMS OLYMPIAD 2020 – GRADE 10 Economics

ROUND 2
Basic concepts and the basic economic problem

1. Which one of the following BEST describes what Economics is about?

A Wealth
B Goods
C Money
D Choices

2. An economist wants to determine the direction and magnitude of the relationship between the price of some goods and the demand for it. The best way to do this is by:

A using a graphical representation.
B creating an economic model.
C using an algebraic formula.
D studying all transactions in the economy on a specific day.

3. An economist determines the relationship between two economic variables, namely the quantity of X that is purchased and the price paid for X. Her research shows that as the price of X rises, the quantity of purchases fall. This relationship can be described as:

A positive.
B negative.
C constant.
D direct.

4. Which one of the following describes goods the best?

	Free goods	Private Goods	Public Goods
A	No opportunity cost	No opportunity cost, non-rivalry and non-excludable	Rivalry and excludable
B	Opportunity cost	No opportunity cost, rivalry and excludable	Rivalry and non-excludable
C	No opportunity cost	Opportunity cost, rivalry and excludable	Non-rivalry and non-excludable
D	Opportunity cost	Opportunity cost, rivalry and non-excludable	Non-rivalry and excludable

5. During the Covid-19 epidemic, the state provided free testing to all citizens. These tests, however, can't be described as free good as because:

A there were opportunity costs, as the tests are paid for out of taxes.
B firms could make a profit.
C other people could not use the test.
D the state could not stop any citizen from using (consuming) the test.

Circular flow & quantitative elements

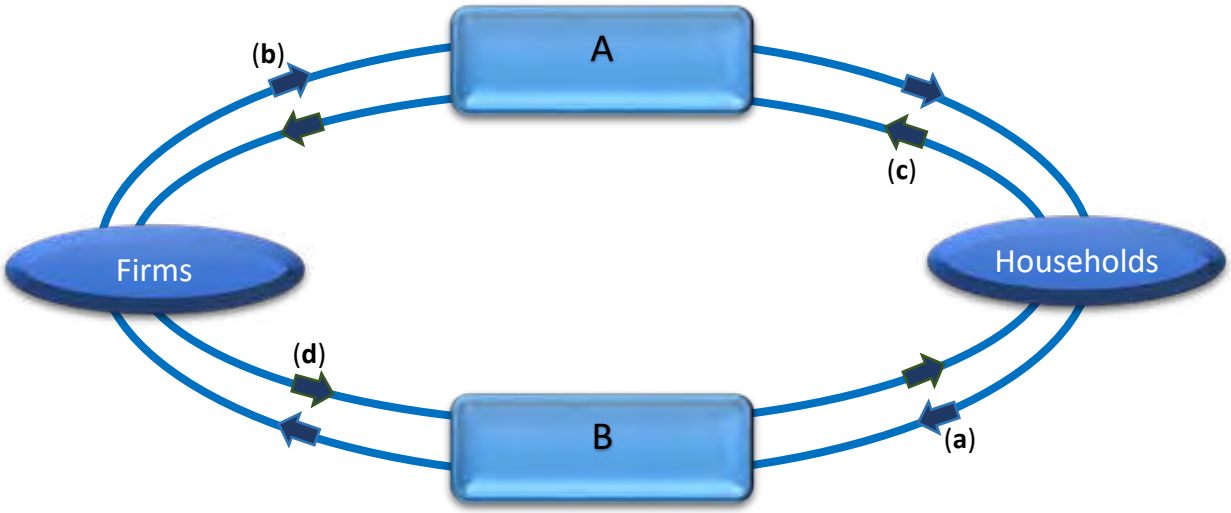

The following illustration depicts flows in the economy. Answer questions 6 to 8.

6. Which sector must be added to this model in order for it to be seen as an open economy?

A The state
B The foreign sector
C The financial sector
D The social sector

7. In an economy as depicted in the model:

A Total Output = Total Income = Total Expenditure
B Total Output > Total Income > Total Expenditure
C Total Output + Total Income = Total Expenditure
D Total Output > Total Income + Total Expenditure

8. The flow indicated as (a) and (b) in the model represents the:

A real flow of money.
B real flow of goods and services.
C flow of money.
D monetary flow of goods and services.

9. Injections in the economy consist of:

A exports, government expenditure and investments.
B imports, savings and taxes.
C exports, investments and savings.
D imports, government expenditure and taxes.

10. During the Covid-19 epidemic, Cuban doctors came to assist South Africa. The remuneration paid to them will:

A have no influence on the national figures of South Africa.
B have no influence on the national figures of Cuba.
C be added to the GNP of South Africa.
D be added to the GNP of Cuba.

Business cycles

The effect of Covid-19
Economists predict that the world economy is already entering a very deep recession, with GDP falling by an estimated 20-25%.

Source: Will 2020 recession become another Great Depression?
26 March 2020 by Tejvan Pettinger

11. Some economists are of the opinion that the economy is going to recover relatively quickly. Which one of the following is a possible indication that their sentiment is plausible?

A People are not buying durable goods now, because of a lack of income. Once the economy is back on track, they may buy more goods.
B It will help if the government decreases unemployment benefits and increases taxes.
C Government intervention should be limited; it is best to let firms and banks go bankrupt so that the financially stronger ones survive.
D Less money must be created in times like these.

12. The fact that many events and projects are cancelled in 2020 due to Covid-19 will:

A increase savings by households, as they are not spending their income.
B lead to a loss of output and income that will be recovered at a later stage.
C result in lost output that will not be recovered.
D lead to a positive multiplier effect.

13. At this stage, China is trying to reopen their economy. They are, however, experiencing a slump in demand for orders. The most plausible reason for this is:

A that workers in China have not returned to work.
B foreign countries are not importing goods from China.
C foreign countries are looking for other national suppliers.
D because China does not want to export goods to other countries.

14. The recovery phase of the business cycle usually:

A begins with low interest rates, and continues with increases in demand and employment, which leads to economic expansion.
B begins with high interest rates, and continues with decreases in demand and employment, which leads to economic expansion.
C begins with low interest rates, and continues with increases in demand and employment, which leads to economic contraction.
D begins with high interest rates, and continues with decreases in demand and employment, which leads to economic contraction.

15. Indicators that confirm a pattern that is in progress are known as _____ indicators.

A lagging
B leading
C coincident
D core

Dynamics of markets

16. The law of diminishing marginal utility is based on various assumptions. Which one is not correct?

A The utility that a consumer gets can be measured and expressed in numbers.
B The consumer is assumed to be rational who measures, calculates and compares the utilities of different commodities and aims at maximising total satisfaction.
C The marginal utility of one commodity has a relation with the marginal utility of another commodity.
D It is assumed that income of the consumer and prices of the goods which the consumer wishes to purchase, remain constant.

17. The following table indicates the total utils (TU) derived from consuming units of ice cream.

Units of ice cream	**1**	**2**	**3**	**4**	**5**	**6**
TU in utils	**20**	**36**	**46**	**50**	**50**	**44**

Which ice cream represents the point of zero utility?
A Ice cream 6
B Ice cream 5
C Ice cream 4
D Ice cream 3

18. A recent study revealed that product Q is a natural antibiotic. This will likely result in _____ for product Q.

A an increase in the demand
B an increase in the quantity demanded
C a decrease in the demand
D a decrease in the quantity demanded

19. In order to expand economic activity, the government gave citizens a R1 000 subsidy when they purchased product R. This will result in _____ for Product R.

A an increase in the quantity supplied
B an increase in supply
C a decrease in the quantity supplied
D a decrease in supply

20. The demand and supply curves for product W are as follow:
Demand – Qd = 3 300 – 2P
Supply – Qs = 500 + 8P

The equilibrium price and equilibrium quantity for product W respectively are:

	Equilibrium Price	**Equilibrium Quantity**
A	R2 800	3 800
B	R3 300	2 800
C	R380	3 540
D	R 280	2 740

Production possibility curves

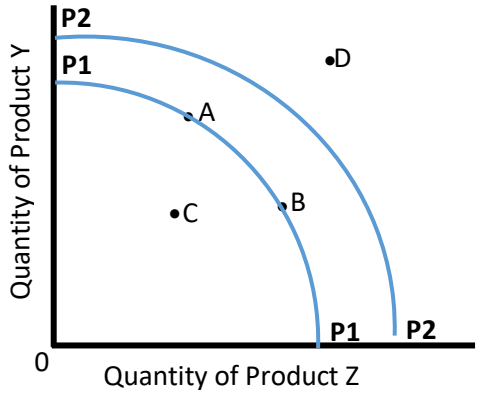

Consider the following curve of Country X and answer questions 22 to 25.

21. A positive change in the economic growth of Country X will be indicated as a change from:

A point A to point B.
B point C to point B.
C point B to point D.
D P1P1 to P2P2.

22. If Country X has a free market system, the combination of Products Y and Z produced will be determined by:

A the state.
B a central planning committee.
C market forces of demand and supply.
D utility and consumption.

23. The economy of Country X may operate at point D if it is:

A not utilising its resources fully.
B being productively efficient.
C a mixed economy.
D trading with other economies.

24. A shift in the curve from P1P1 to P2P2 may be caused by:

A an increase in demand.
B a decrease in government expenditure.
C an increase in workers' productivity.
D productive inefficiency.

25. If Country X produces at point C, it is seen as:

A allocative inefficient.
B Y inefficient.
C consumer inefficient.
D productively inefficient.

Public sector's involvement and intervention in the market

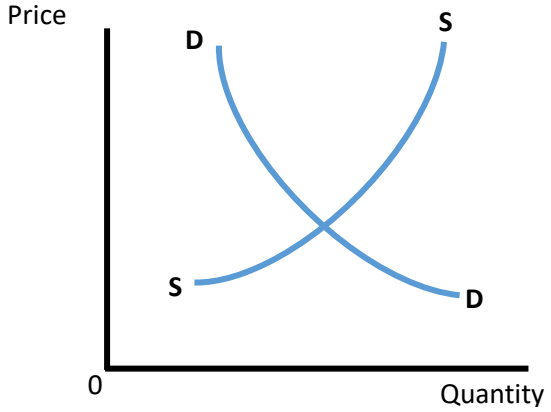

Study the following demand and supply curve of Product H. Answer questions 26 to 28.

26. If a price ceiling for Product H is instituted below the indicated market equilibrium:

A the quantity demanded will rise and the quantity supplied will decrease; thus, a shortage will occur.
B the quantity demanded will rise and the quantity supplied will decrease; thus, a surplus will occur.
C the quantity demanded will decrease and the quantity supplied will increase; thus, a shortage will occur.
D the quantity demanded will decrease and the quantity supplied will increase; thus, a surplus will occur.

27. If the government implements a higher VAT rate on product H:

A the supply curve will shift to the right; thus, the equilibrium price will decrease and the equilibrium quantity will increase.
B the supply curve will shift to the left; thus, the equilibrium price will decrease and the equilibrium quantity will increase.
C the demand curve will shift to the right; thus, the equilibrium price will increase and the equilibrium quantity will increase.
D the demand curve will shift to the left; thus, the equilibrium price will decrease and the equilibrium quantity will decrease.

28. Which one of the following statements is true?

A A price ceiling is an economic condition of changes in the market forces.
B A price ceiling does not change the equilibrium price.
C A price floor is a legal maximum price.
D A price ceiling is a legal minimum price.

29. The minimum wages for domestic workers as set by the government is an example of:

A a price ceiling.
B a price floor.
C an equilibrium price.
D a market price.

30. The government implements a subsidy per unit. As a result of this, the equilibrium quantity changes from 180 to 200 and the equilibrium price from R40 to R35. The subsidy will cost the government:

A R100
B R800
C R700
D R900

SAICA
THE SOUTH AFRICAN INSTITUTE OF CHARTERED ACCOUNTANTS

YOUR ROADMAP TO BECOMING A CA(SA)

1 THE RIGHT CHOICE

When picking your subjects, make the right career choices. **Take Maths**, and English and study hard to achieve a Level 5 pass (or more) in Grade 12.

2 THE RIGHT UNIVERSITY

Study a BCom undergraduate and postgraduate degree (Certificate in the Theory of Accounting [CTA] or equivalent) from a university accredited by the South African Institute of Chartered Accountants (SAICA).

3 THE RIGHT TRAINING

Enter a 3-year training programme with a SAICA accredited training office to gain real life, on-the-job work experience.

4 THE RIGHT SKILL

Study for and pass the 2 SAICA qualifying exams – the Initial Test of Competence (ITC) and the Assessment of Professional Competence (APC).

5 THE RIGHT CAREER

Leaders never quit! Cas(SA) are leaders in their industries – once you've passed your exams and completed your training programme, register with SAICA to become a CA(SA).

www.saica.co.za\becomeaCA

PROVERTO
Educational Publishers • Opvoedkundige Uitgewers
www.proverto.co.za

ECONOMICS OLYMPIAD GRADE 10 - 2020

past paper

MEMORANDUM

	ANSWER
	LOWER LEVEL
	MODERATE LEVEL
	HIGHER LEVEL

ROUND ONE: 30 Questions

TOPICS		A		B		C		D	
BASIC ECONOMIC CONCEPTS	1.								
	2.								
	3.								
	4.								
	5.								
	6.								
	7.								
	8.								
	9.								
	10.								
THE CIRCULAR FLOW	11.								
	12.								
	13.								
	14.								
	15.								

TOPICS		A		B		C		D	
	16.								
	17.								
QUANTITATIVE ELEMENTS	18.								
	19.								
	20.								
	21.								
	22.								
	23								
	24.								
	25.								
	26.								
	27.								
	28.								
	29.								
	30.								

	ANSWER
	LOWER LEVEL
	MODERATE LEVEL
	HIGHER LEVEL

ROUND TWO: 30 Questions

	A		B		C		D	
1.								
2.								
3.								
4.								
5.								
6.								
7.								
8.								
9.								
10.								
11.								
12.								
13.								
14.								
15.								

	A		B		C		D	
16.								
17.								
18.								
19.								
20.								
21.								
22.								
23								
24.								
25.								
26.								
27.								
28.								
29.								
30.								

DON'T JUST STRIVE FOR EXCELLENCE, BECOME IT.

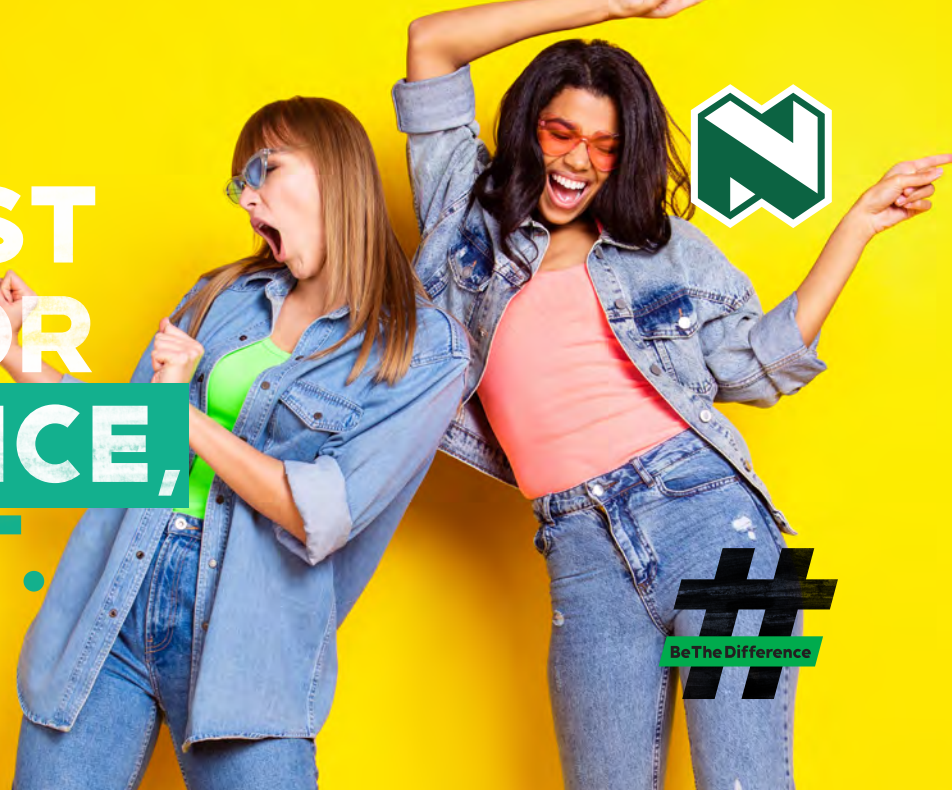

Be a #YoungDifferenceMaker

AT NEDBANK WE BELIEVE IN USING OU FINANCIAL EXPERTISE TO DO GOOD BY ASSISTING BRIGHT YOUNG LEADERS TO PURSUE THEIR ACADEMIC DREAMS.

The Nedbank External Bursary Programme aims to fund academically deserving students who do not have the financial means to study fulltime towards a first undergraduate degree or diploma at a South African public university or university of technology.

Bursaries are awarded to address scarce and future skill requirements in the financial sector with specific focus on **Green Economy** skills.

CRITERIA FOR SELECTION:

To be eligible for the Nedbank bursary, you must:

- **be a South African citizen;**
- **have a proven financial need, as determined by your**
- **household income;**

have achieved:

- a minimum academic average of 65% in the year that you are applying for the bursary; and
- a minimum academic average of 65% for the required subjects aligned with the qualification you plan to study towards at university; and
- **not have completed your grade 12 or senior certificate with mathematics literacy; and**
- **have successfully obtained admission approval to a South African public university or university of technology for the undergraduate qualification you plan to study towards.**

THE APPLICATION PROCESS:

We screen bursary applications against our external bursary selection criteria and we award bursaries through the Nedbank Educational Trust, at the sole discretion of the trust.

IF YOU ARE SHORTLISTED, WE WILL ASK YOU TO:

- submit the relevant documents for financial review;
- participate in psychometric and other assessments; and
- attend an interview.

For the complete application process and a list of required documents, please visit our website at **www.nedbank.co.za/bursary.**

There you can also find more information on opening dates and apply online.

All candidates will receive **feedback on the status** of their application at the completion of the recruitment and selection process (expected to be completed by the end of 2021).

Contact information
Email: Unlockyourambition@nedbank.co.za

Bursaries are granted at Nedbank's sole discretion.

see money differently

NEDBANK